INVERNESS SHIRE BRANCH OF THE PONY CLUB

MINI BADGE WORKBOOK

POINTS OF TACK - SADDLERY

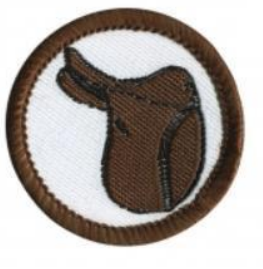

What you must do

Show and name:

Bridle

- Reins
- Bit
- Noseband

Saddle

- Stirrup
- Girth
- Pommel

1. Complete the attached workbook
2. Email to ec.ashburn@btinternet.co.uk

Can you identify and label the saddle and the bridle in the picture below?

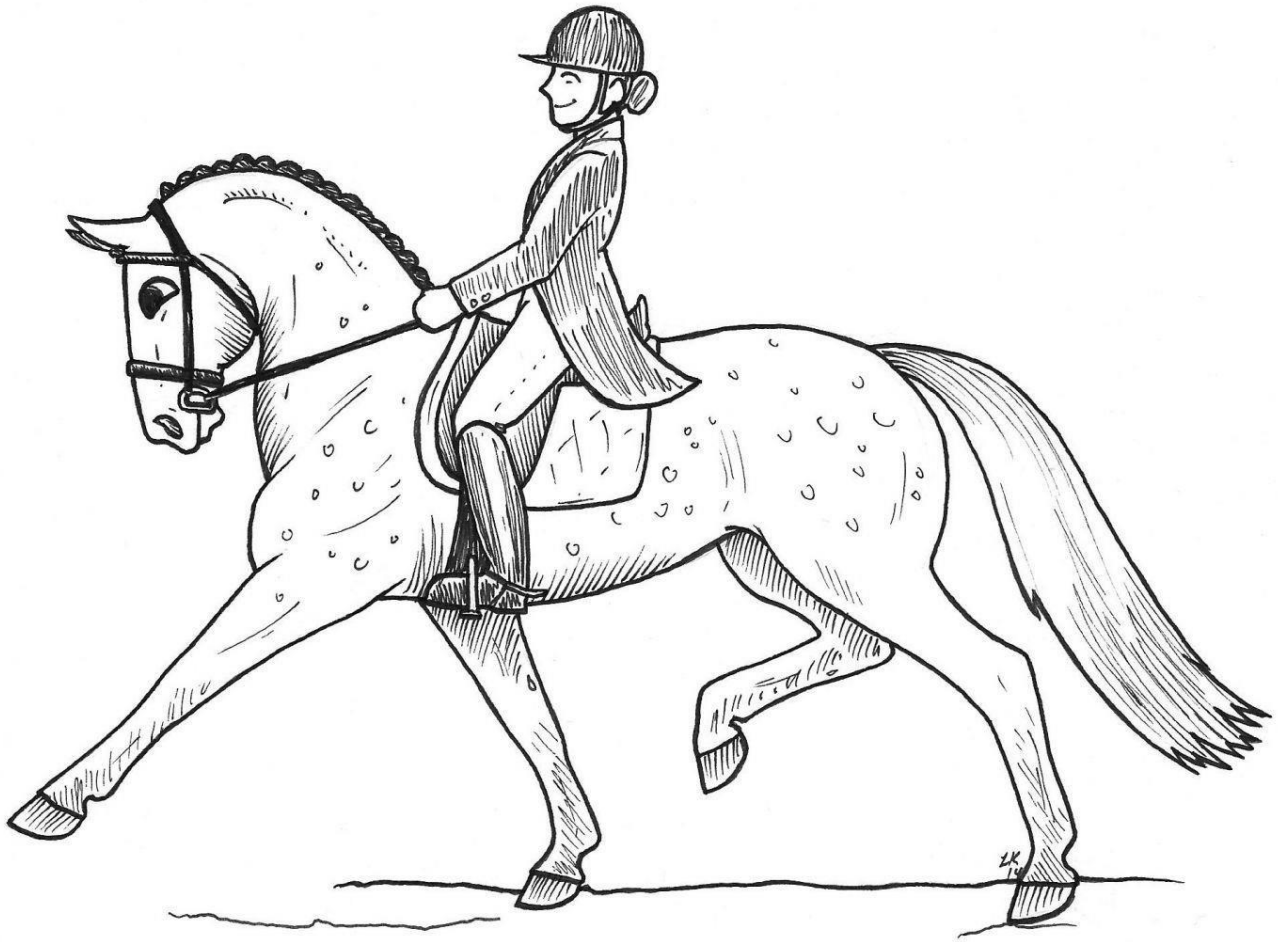

Using the words provided, fill in the blank boxes for each of the parts of the bridle.

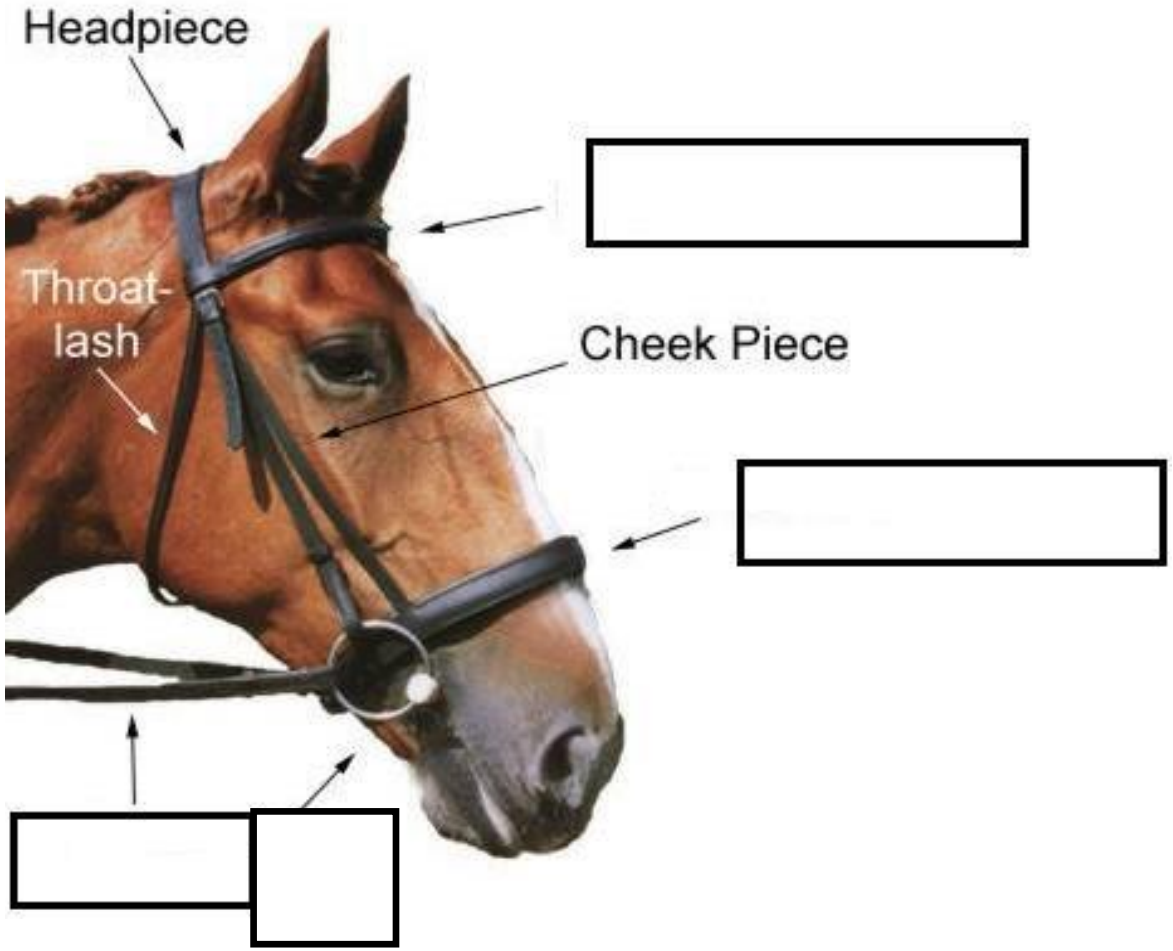

Bit

Reins

Noseband

Browband

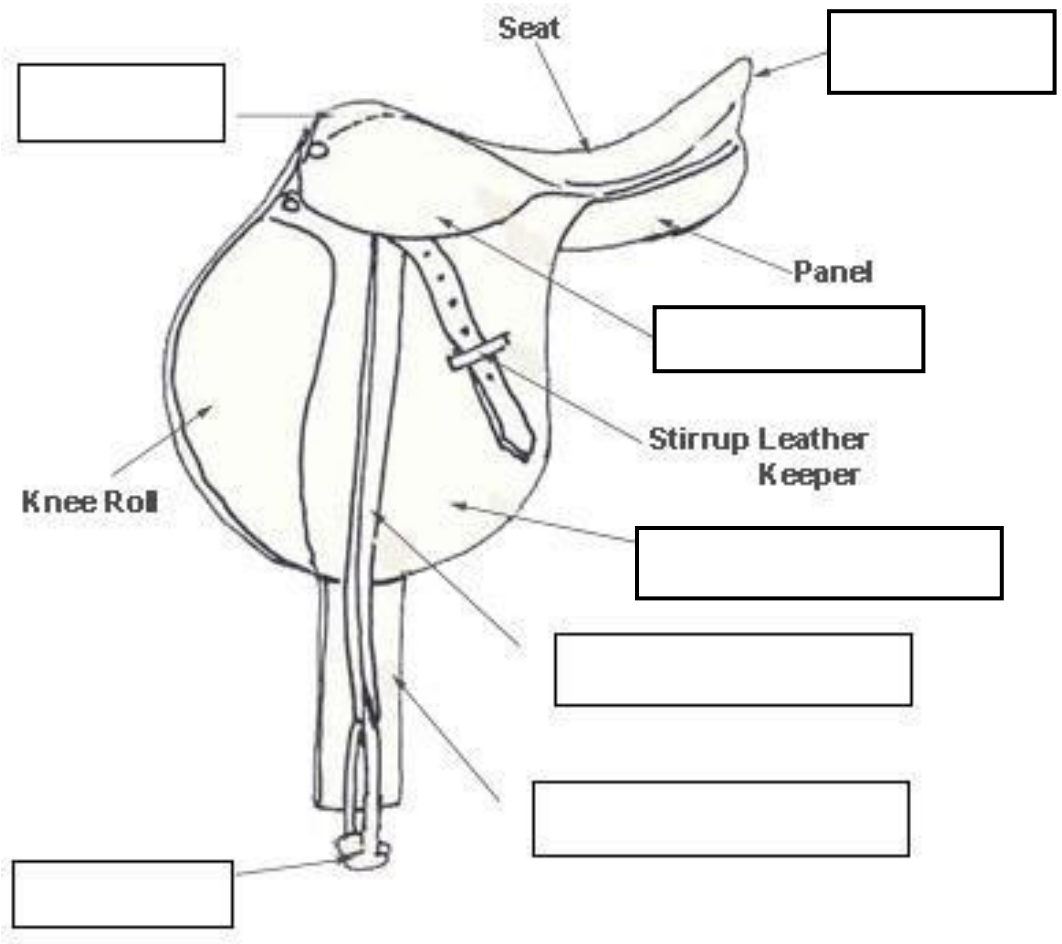

Using the words provided, fill in the blank boxes with each of the parts of the saddle.

Stirrup iron

Stirrup leather

Pommel

Girth

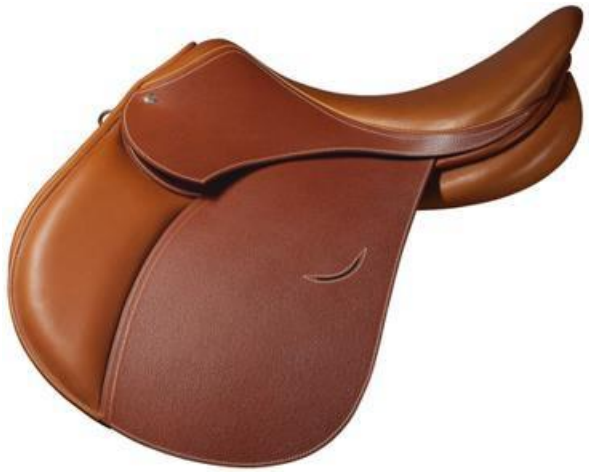

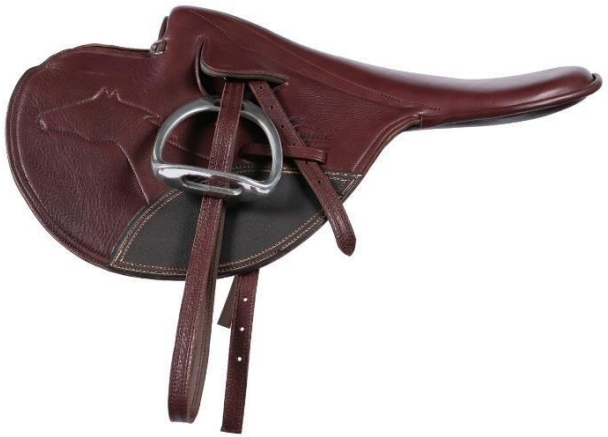

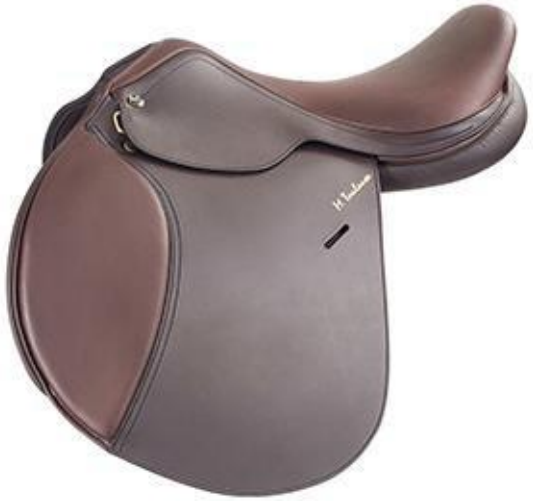

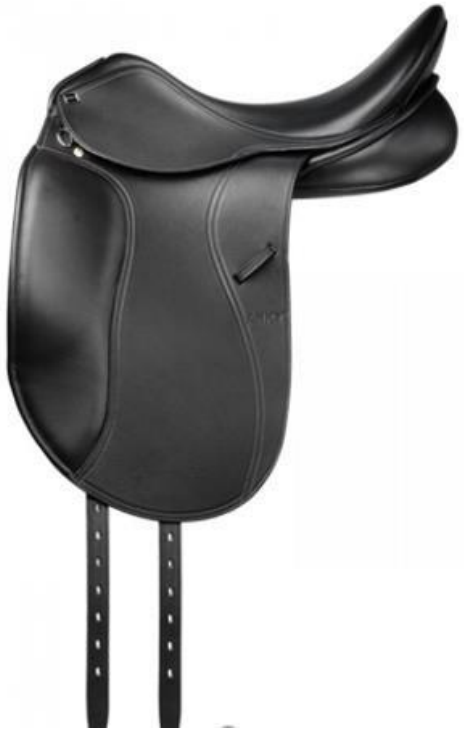

Match each of the different saddles to the correct picture.

General Purpose Saddle

Dressage Saddle

Racing Saddle

Jumping Saddle

Read each of the descriptions below and identify the equipment being described.

1. The part of the bridle that the rider holds.

Answer: _____

2. This is often used under the saddle to protect both the underneath of the saddle and the horse's back.

Answer: _____

3. The part of the bridle that goes in the horses mouth.

Answer: _____

Colour in this picture.

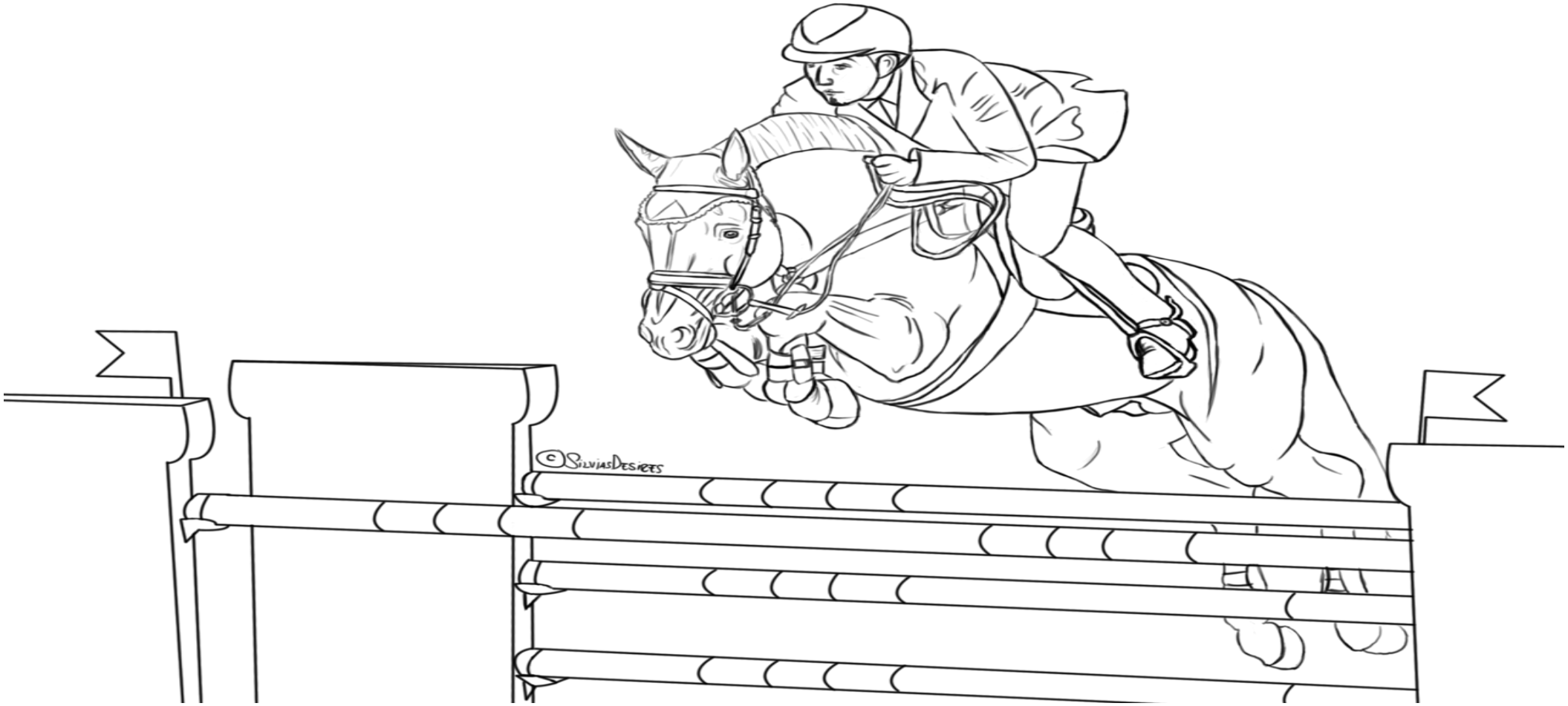

Can you spot 15 differences between these two pictures

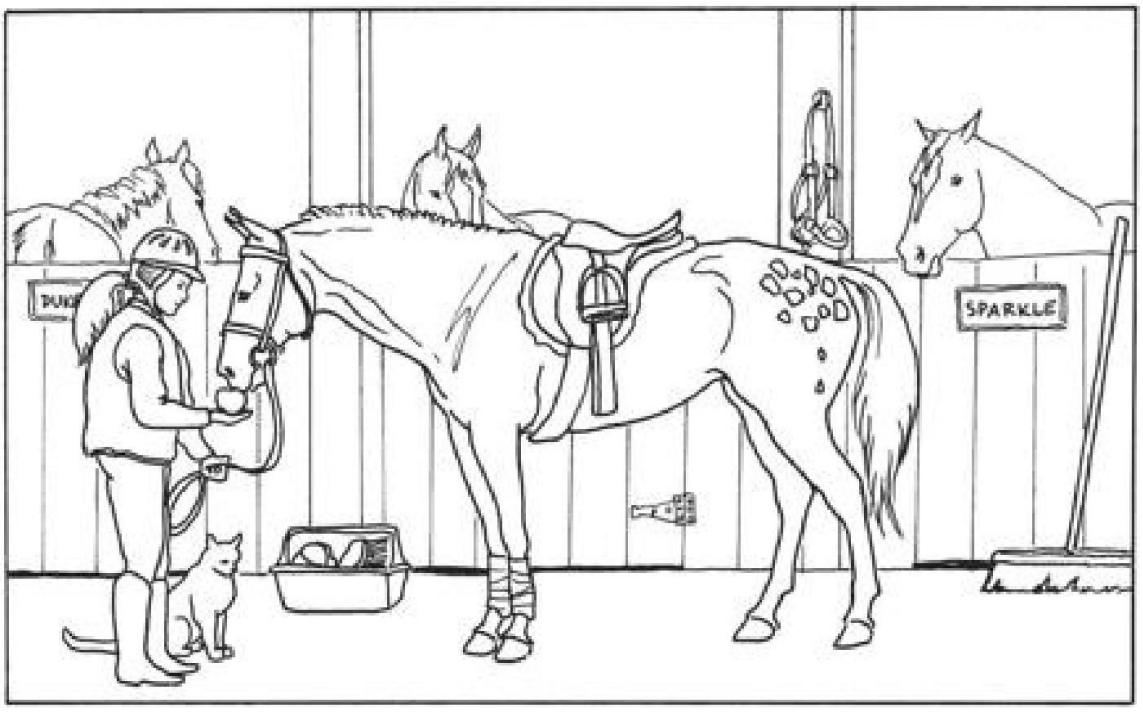

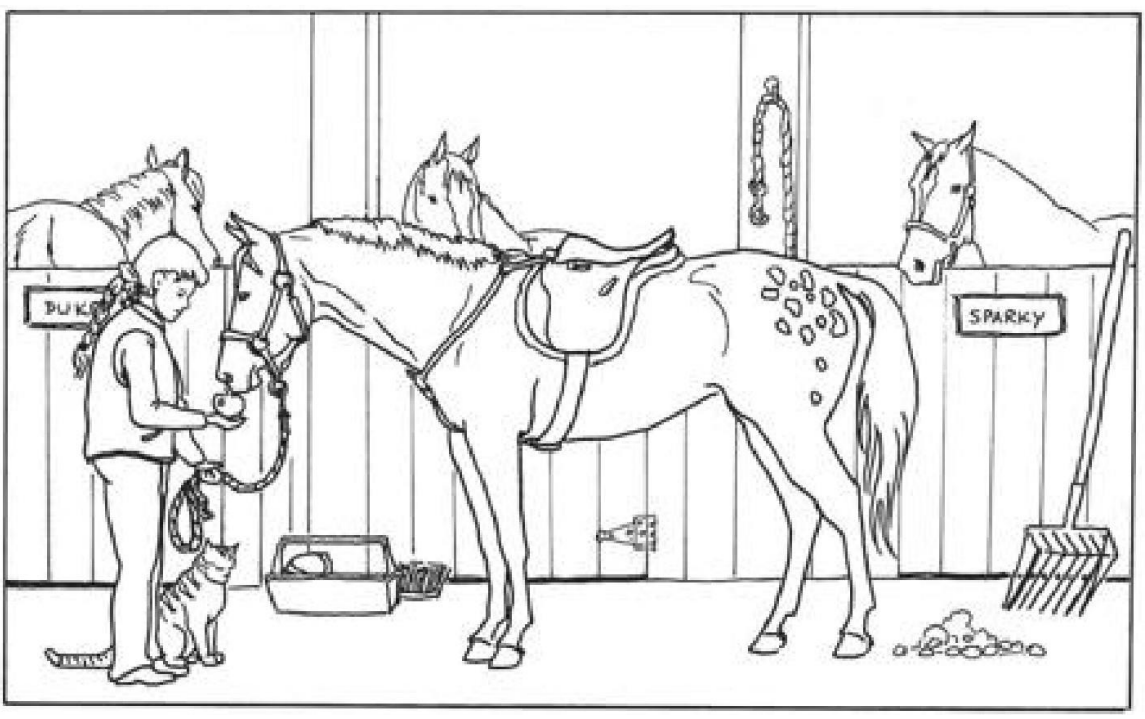